Name: _____ Date: _____

How many?

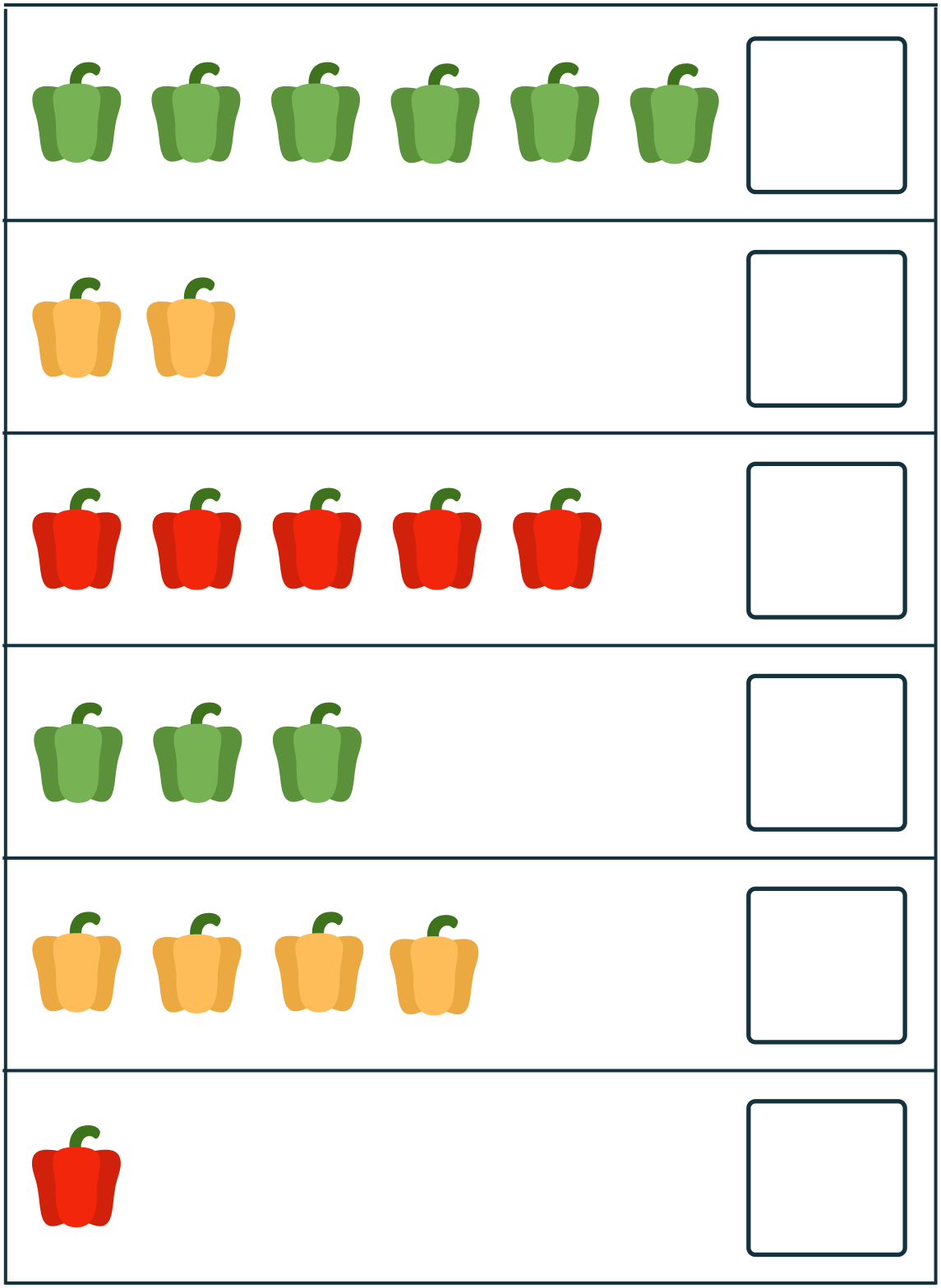

Count the peppers and glue the correct numbers (1–10) in the boxes.

1

2

3

4

5

6

7

8

9

10

This institution is an equal opportunity provider.

Name: _____ Date: _____

How many?

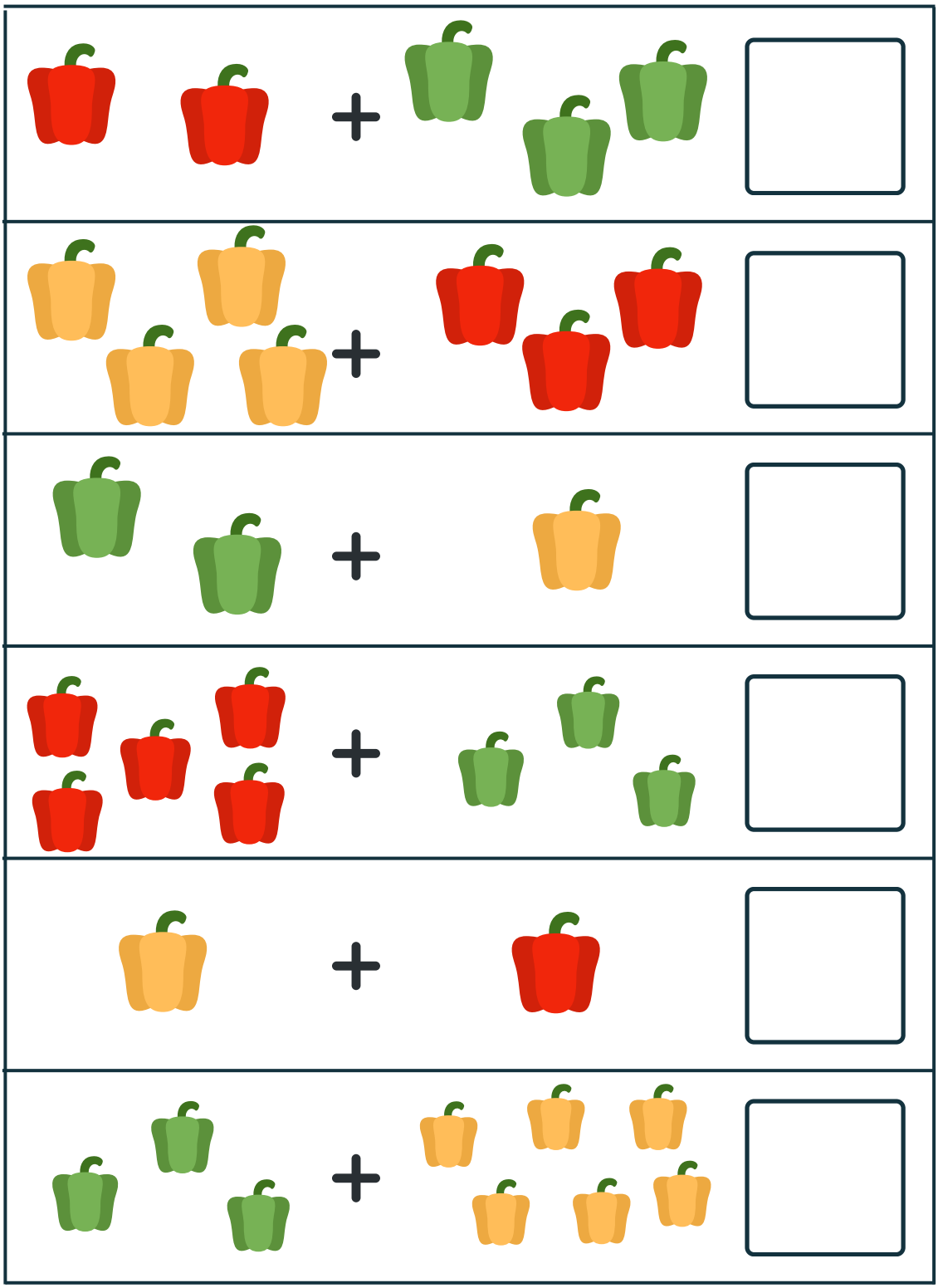

Add the peppers and write the numbers (1–10) in the boxes.

This institution is an equal opportunity provider.

Name: _____ Date: _____

How many?

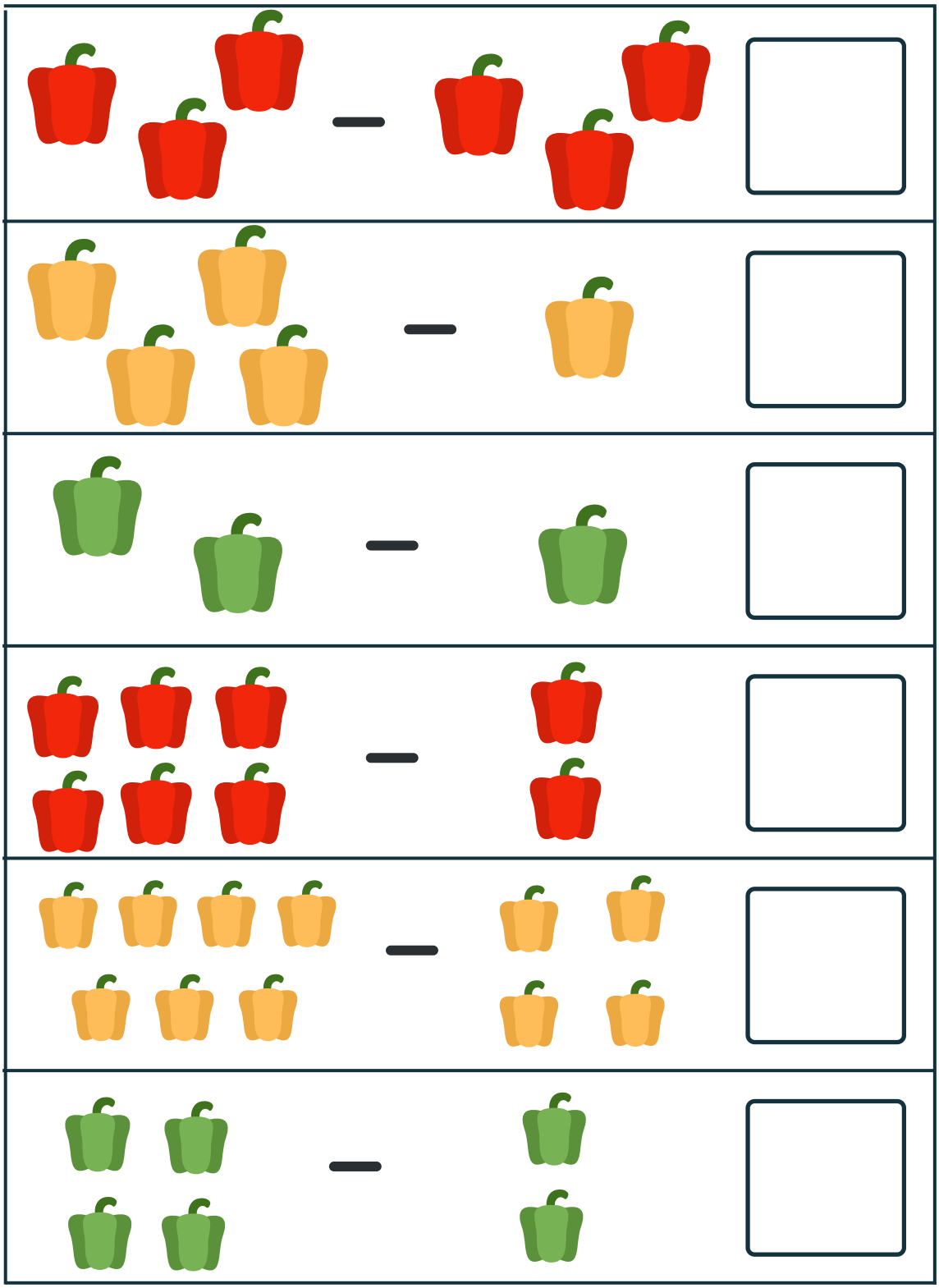

Substract the peppers and write the numbers (1–10) in the boxes.

This institution is an equal opportunity provider.